Skolnik's Op Amps 101 Challenge

Try our brainteaser and have some fun!

Press "page down" to continue.

SKOLNIK
Technical Training Institute

What is the output voltage?

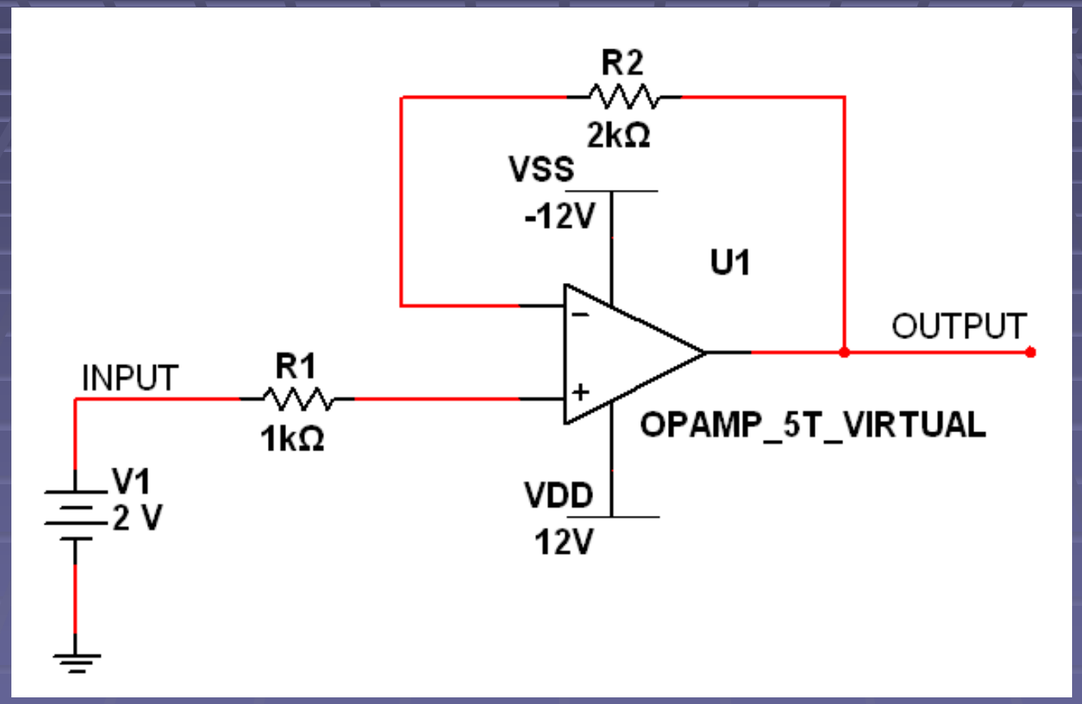

The power supplies are connected to the correct pins.

SKOLNIK
Technical Training Institute

Press the "page down" to move to the next slide.

ANSWER

- If you guessed +2V, congratulations!

SKOLNIK
Technical Training Institute

Press the “page down” to move to the next slide.

What is the function of this circuit?

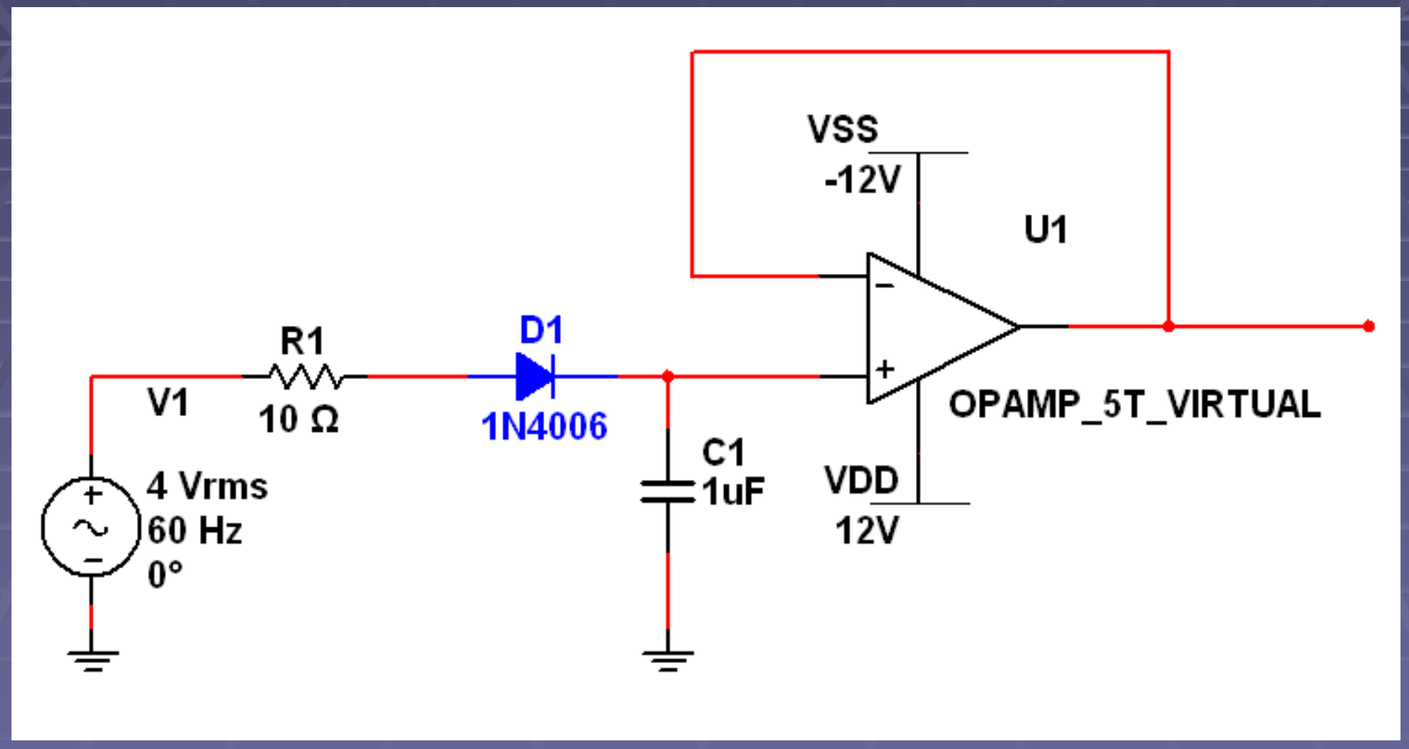

SKOLNIK
Technical Training Institute

Press the "page down" to move to the next slide.

ANSWER

- Peak detector? Good job. Give yourself 5 points.
- However, did you catch the fact that it will not work at all? *It will <u>not work at all</u> due to I_{bias} issues. By the way, this is a very common problem amongst inexperienced design engineers.*

SKOLNIK
Technical Training Institute

Press the "page down" to move to the next slide.

What is the output of this Voltage Follower?

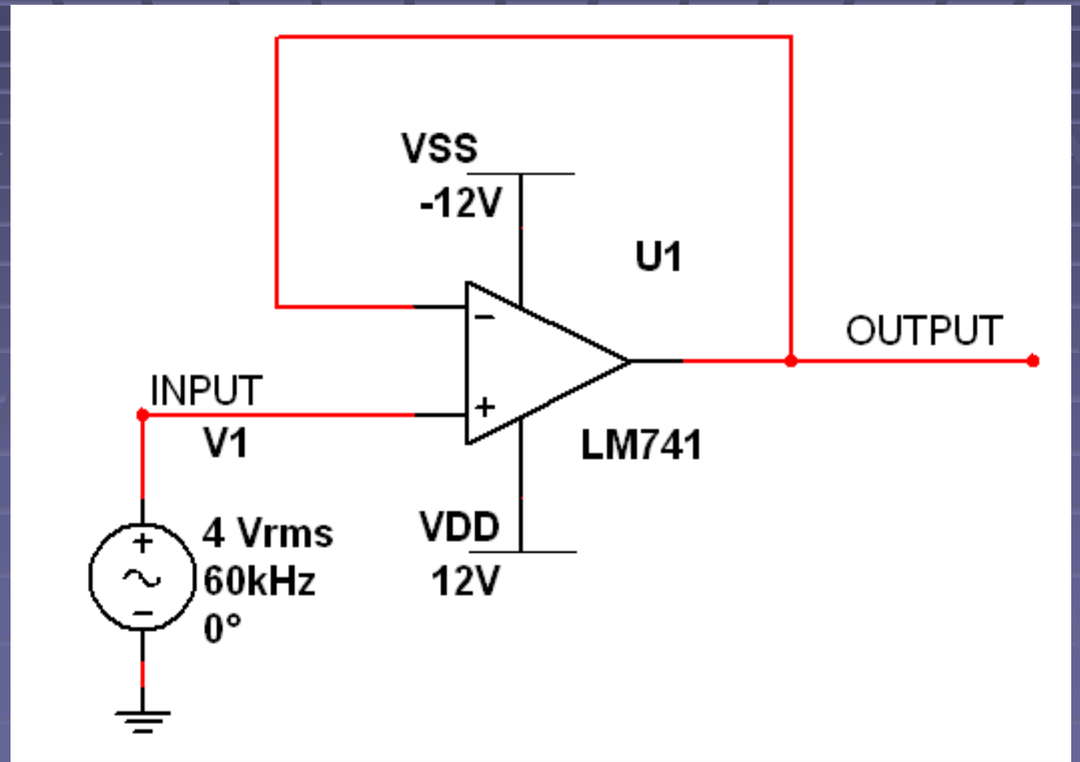

SKOLNIK
Technical Training Institute

Press the "page down" to move to the next slide.

ANSWER

- If you guessed 4Vrms @ 60 kHz, then you are <u>incorrect</u>.
- Why? We will give you one hint.

SKOLNIK
Technical Training Institute

Press the “page down” to move to the next slide.

Hint…

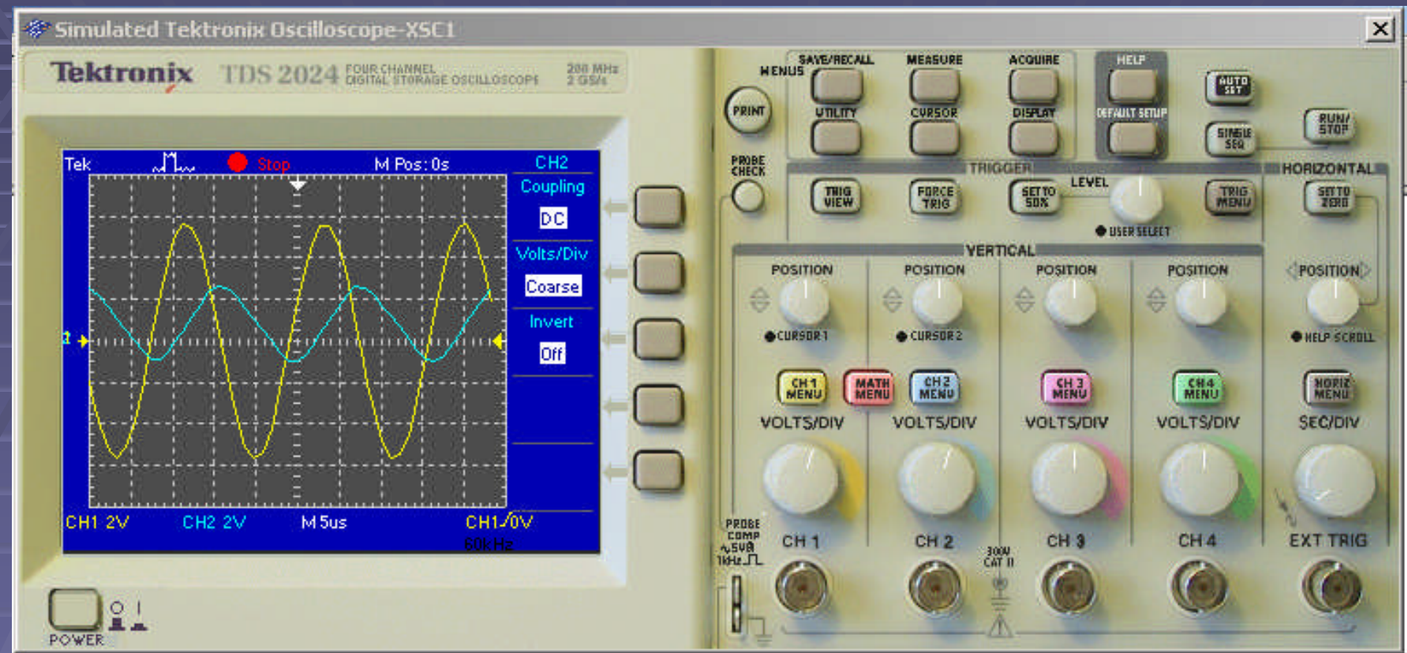

This is the scope showing the input (yellow) and the output (blue). The vertical sensitivities are the same for channel 1 & 2. The problem is that output voltage is definitely lower in amplitude than the input.

SKOLNIK
Technical Training Institute

Press the "page down" to move to the next slide.

ANSWER

- The LM741 has a maximum GBW and slew rate. Since the signal amplitude is considered to be large, the slew rate limitation is dominant and prevents an accurate signal at the output.
- The amplitude is less than expected. Notice the phase-shift from the input to the output, as well.

SKOLNIK
Technical Training Institute

Press the "page down" to move to the next slide.

Last challenge…

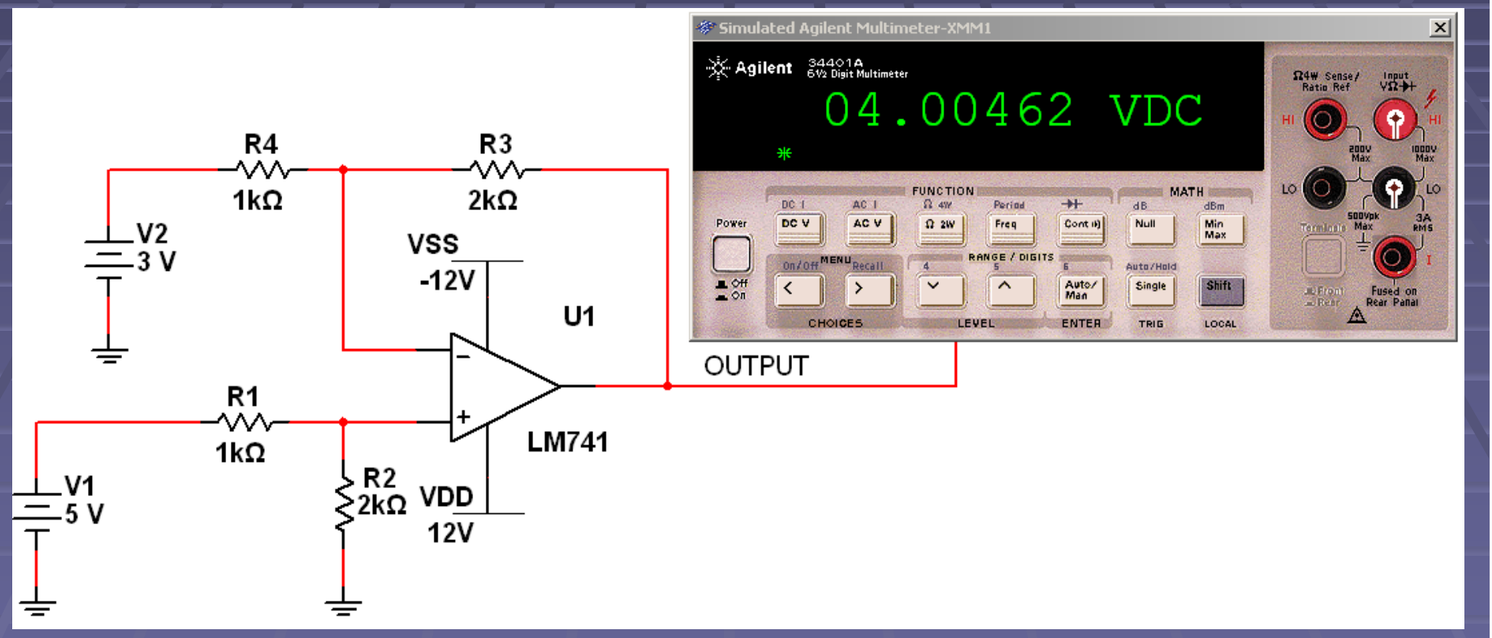

This circuit is working beautifully. Can you guess its name?

SKOLNIK
Technical Training Institute

Press the "page down" to move to the next slide.

ANSWER

- A differential amplifier with a gain of 2.
- Now for the *real* challenge…the next slide is the same circuit with a resistor shorted across its leads. Can you determine which resistor is shorted out (from lead to lead, i.e. it looks like a zero Ohm resistor)?

SKOLNIK
Technical Training Institute

Press the "page down" to move to the next slide.

Which resistor is shorted out?

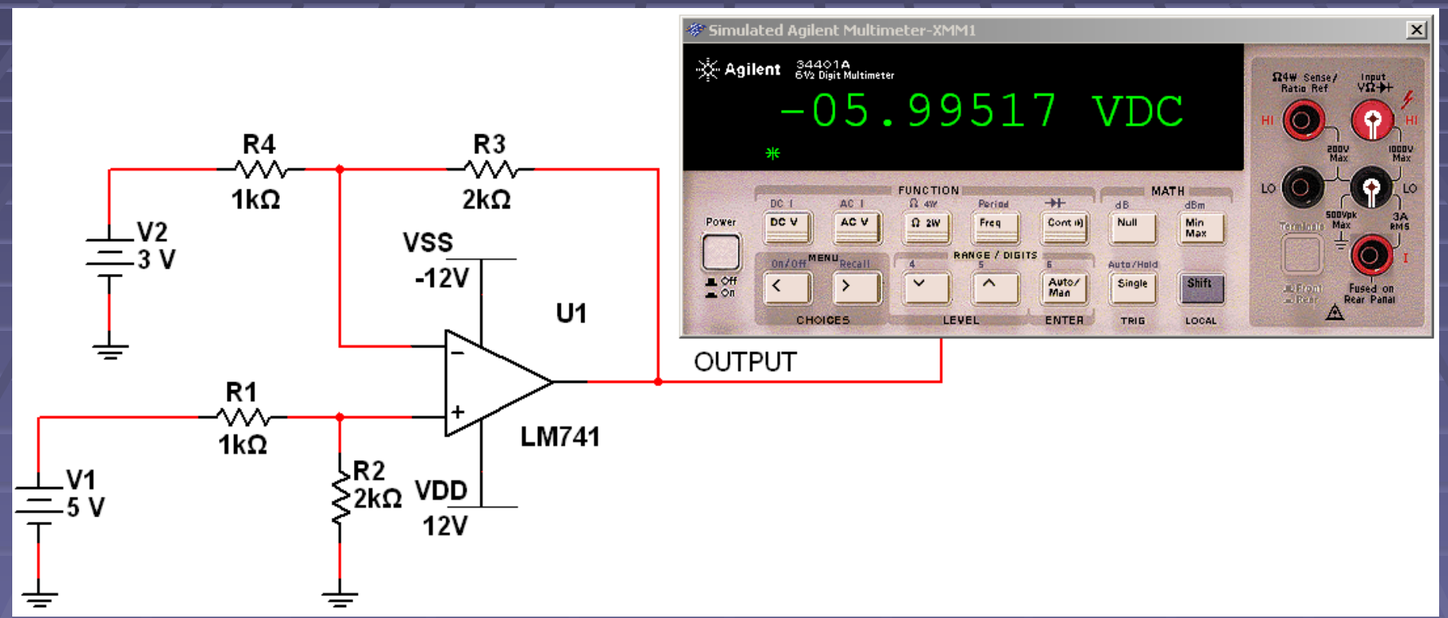

SKOLNIK
Technical Training Institute

Press the "page down" to move to the next slide.

Op-Amp 101 Class

- We hope you enjoyed these brainteasers.
- These are a few of the many concepts that we explore in the Skolnik Technical Training Op-Amps 101 class.
- Click here to learn more about Skolnik's Op-Amps 101 class.

SKOLNIK
Technical Training Institute

The End